Name_____ Date _____

Adding

Count the two sets of objects on each line.
Write the sum (total number of objects)in the box.

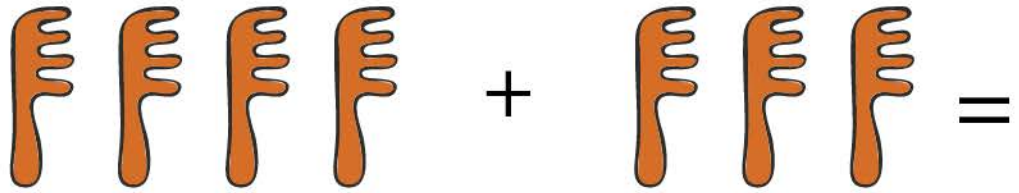	
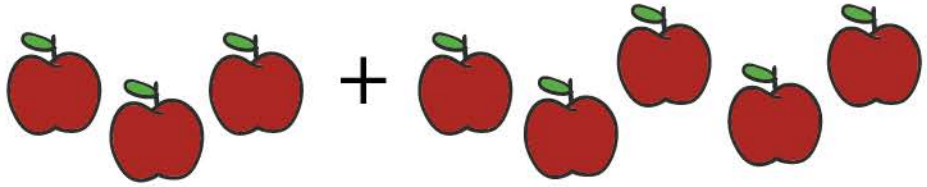	
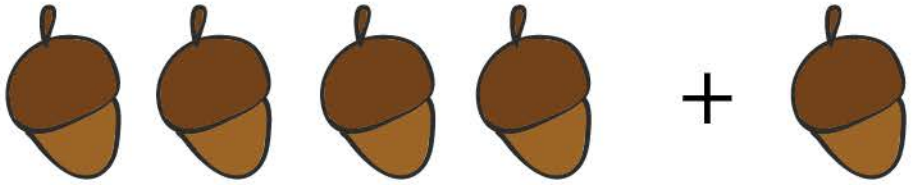	
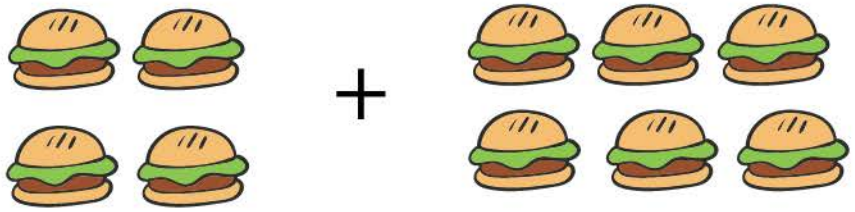	
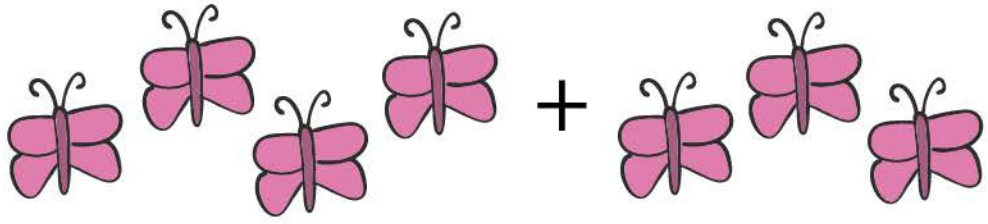	
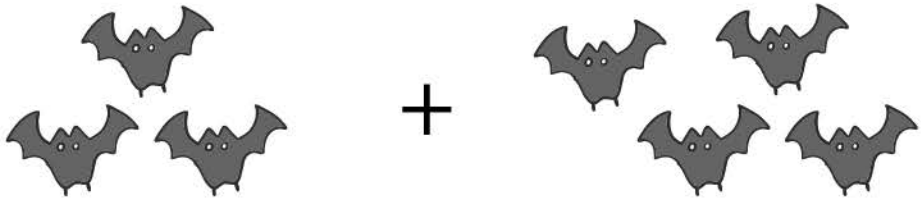	