Name_____ Date _____

Circle all the sets of six items and all the numbers 6.

7	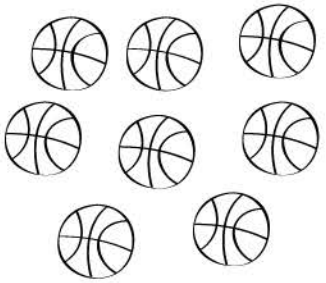	6	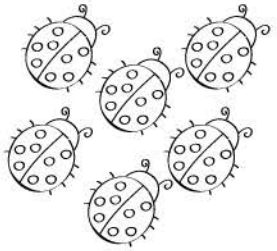
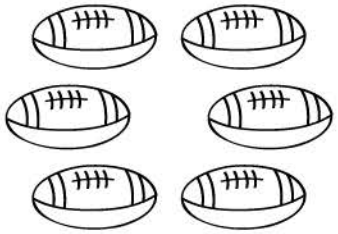	6	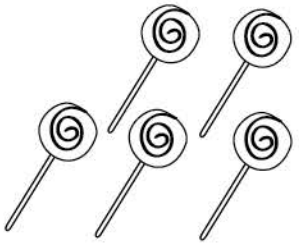	4
3	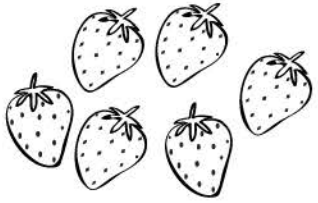	6	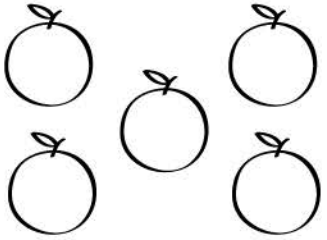