Name_____ Date_____

Count and Graph

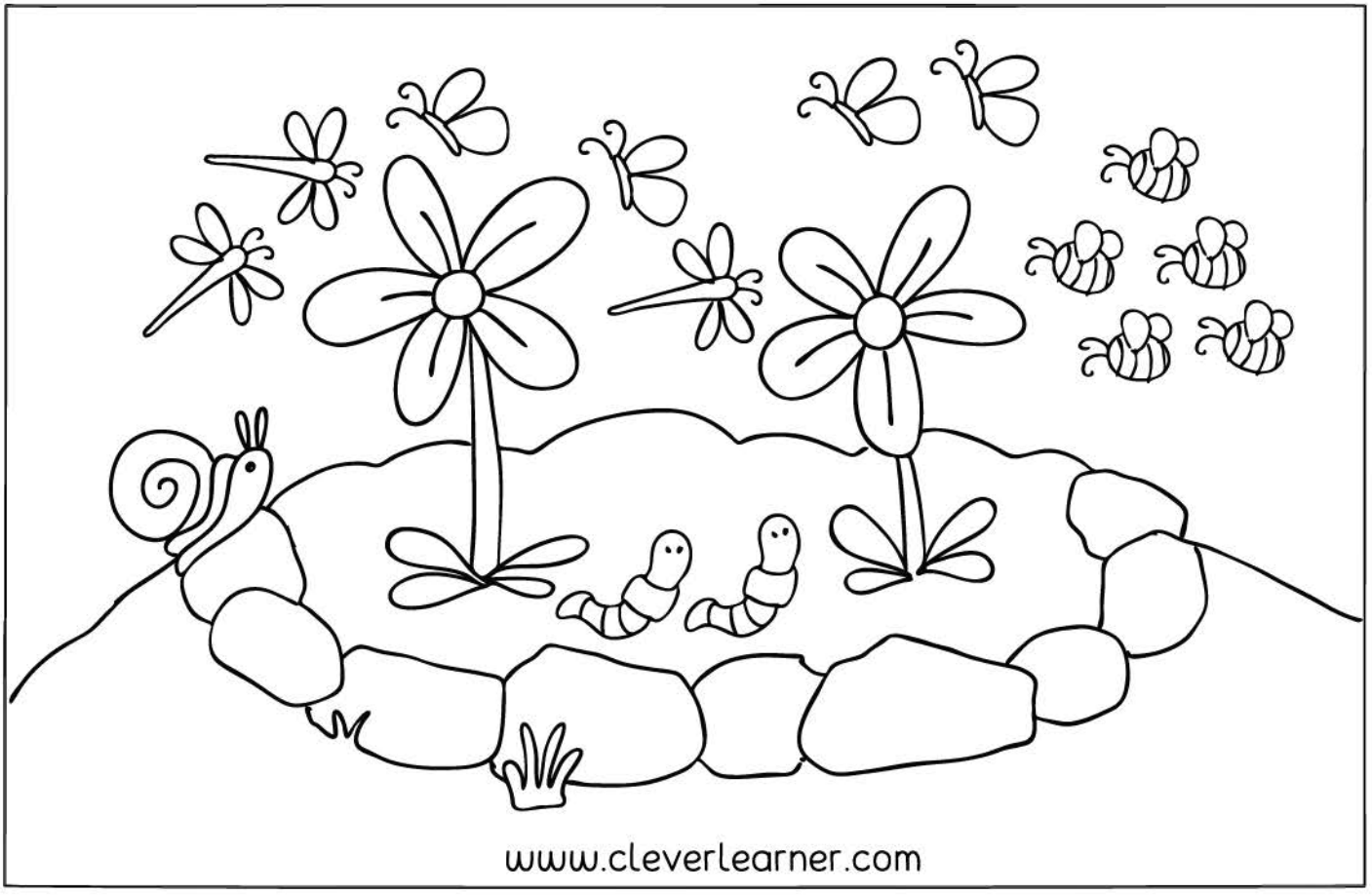

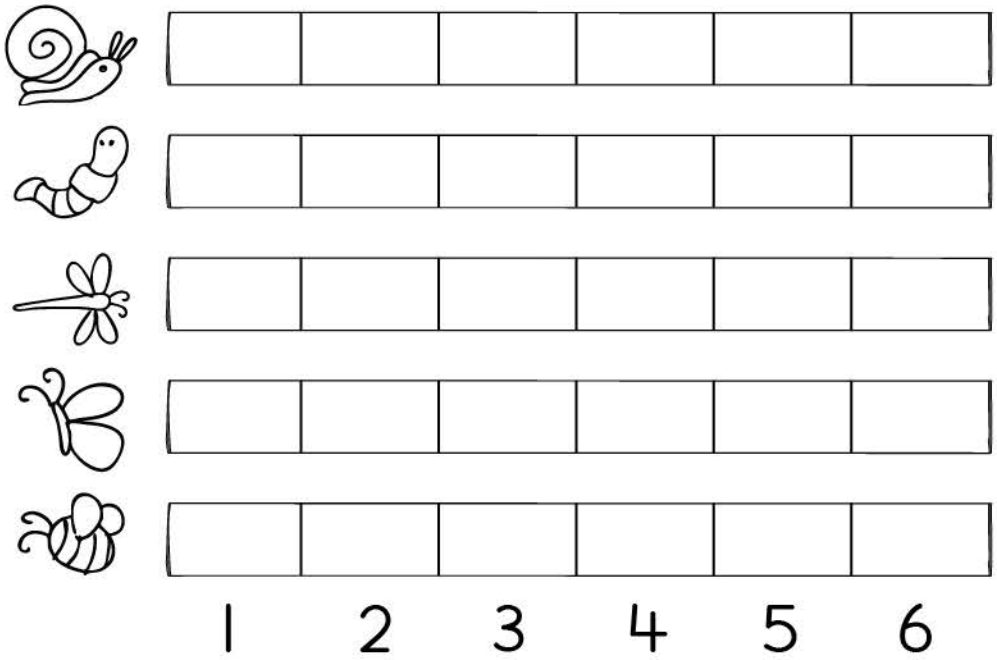

Color the flower bed. Count and graph the numbers in the table below.