Name_____ Date_____

Count and Graph

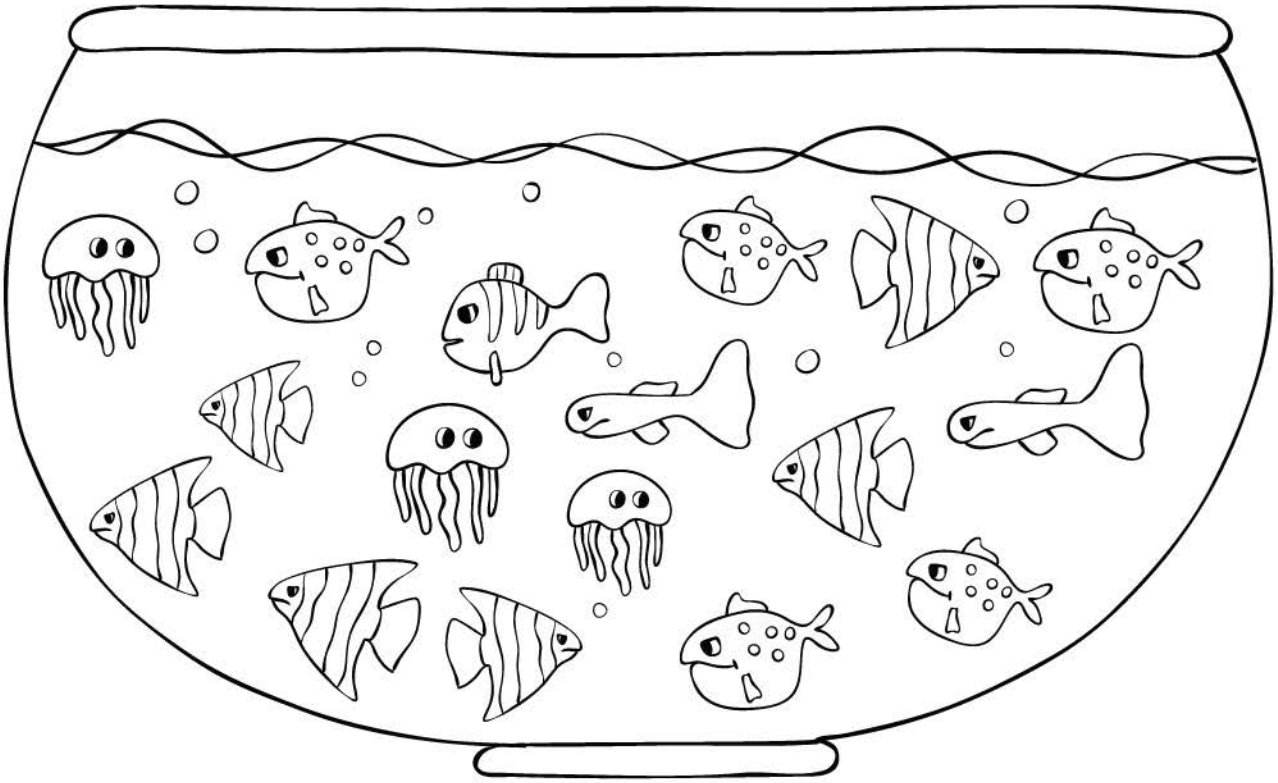

Color the fish bowl. Count and graph the numbers in the table below.

www.cleverlearner.com

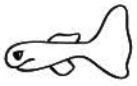						
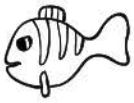						
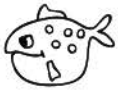						
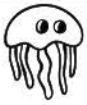						
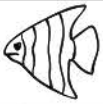						
	1	2	3	4	5	6