Name_____ Date_____

Count the dots and write the numbers. Add the dots!

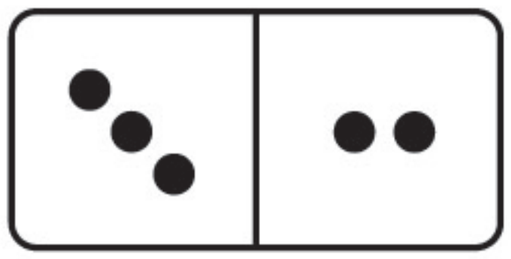

___ + ___ = ___

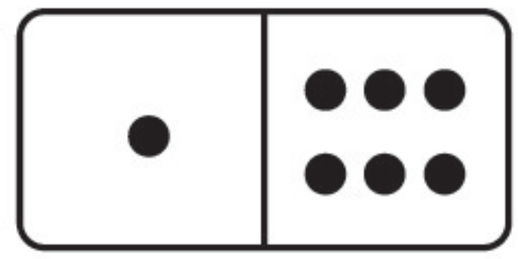

___ + ___ = ___

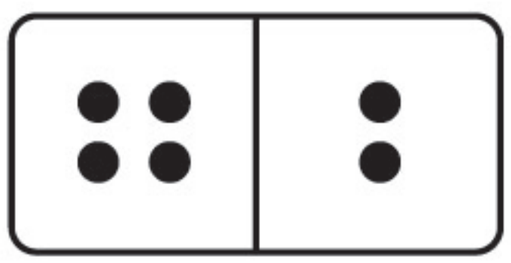

___ + ___ = ___

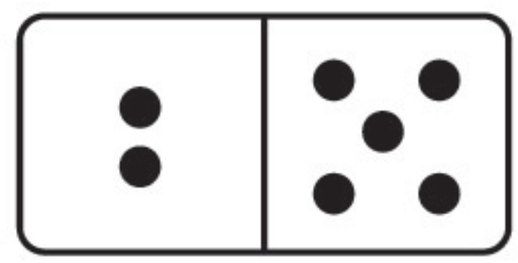

___ + ___ = ___

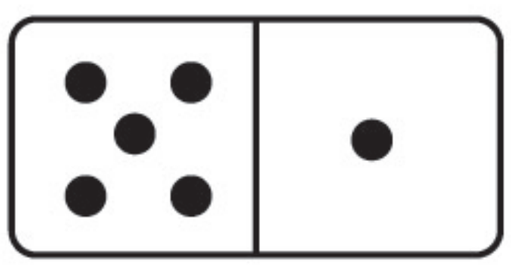

___ + ___ = ___

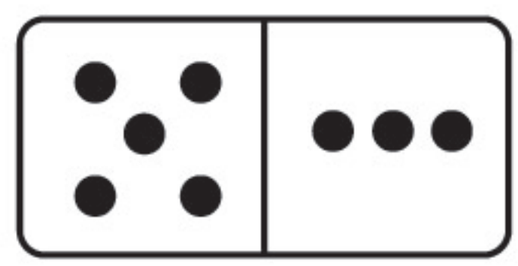

___ + ___ = ___

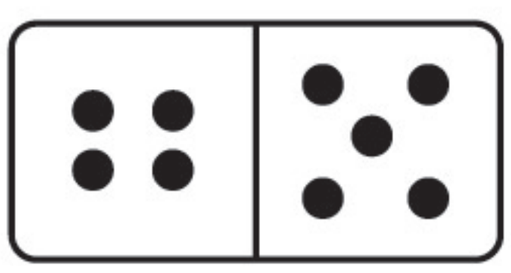

___ + ___ = ___

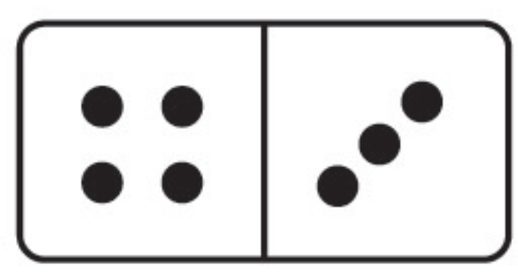

___ + ___ = ___