Name_____ Date_____

Draw and Add Domino Dots

In the sets of dominos below, draw dots on each card to make 5. Write the addition sentence below it.

Example:

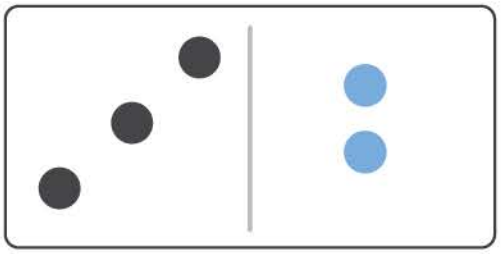

3 dots + 2 dots = 5 dots

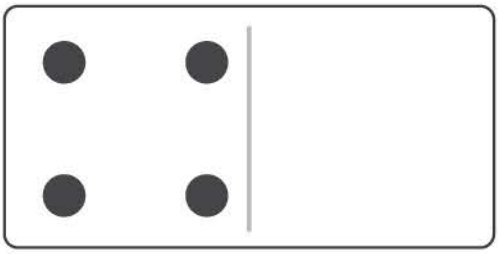

___ dots + ___ dots = ___ dots

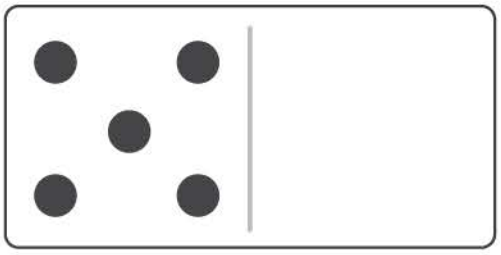

___ dots + ___ dots = ___ dots

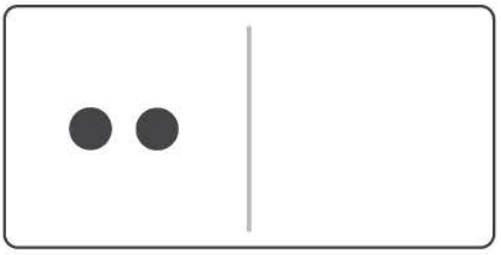

___ dots + ___ dots = ___ dots

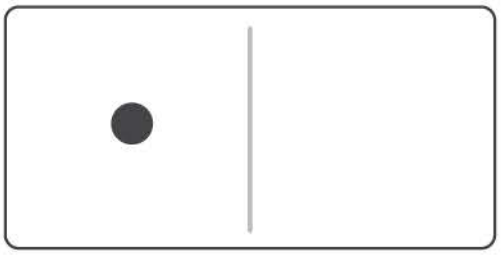

___ dot + ___ dots = ___ dots

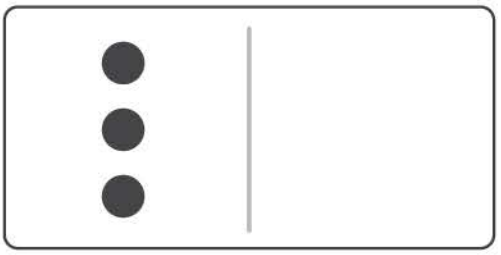

___ dots + ___ dots = ___ dots