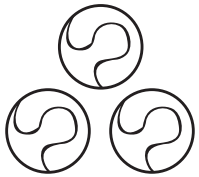

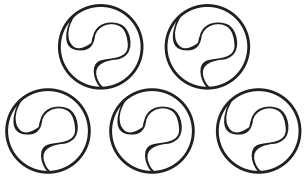

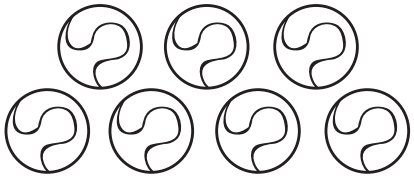

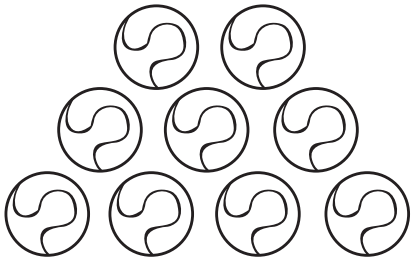

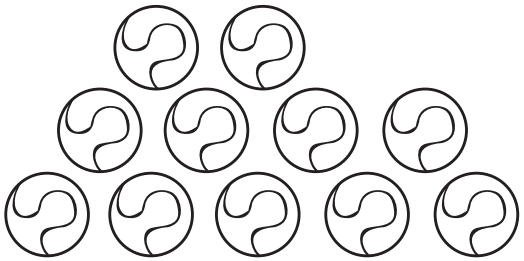

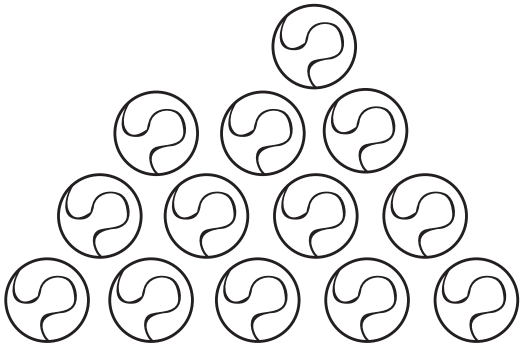

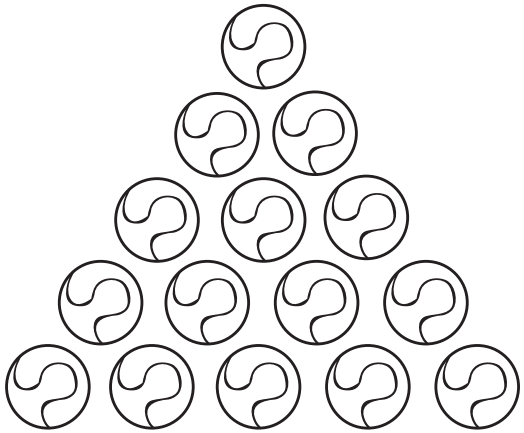

Number Skipping | The balls below are increasing in quantities of two. Count each set and write them down.

Name_____