**Number Skipping** | The fish bowls below have fishes increasing in quantities of two. Count and write them down.

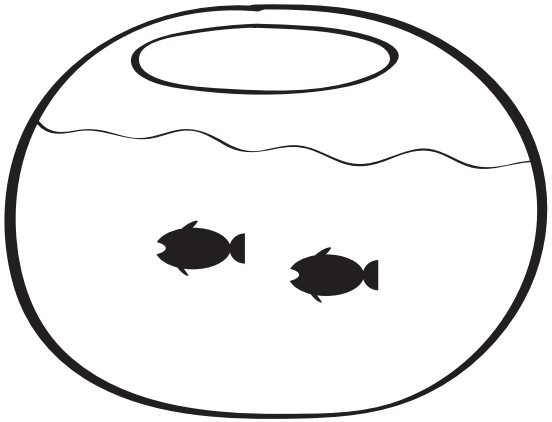

_____

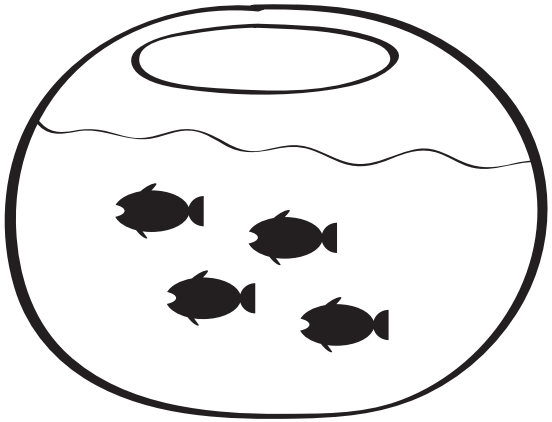

_____

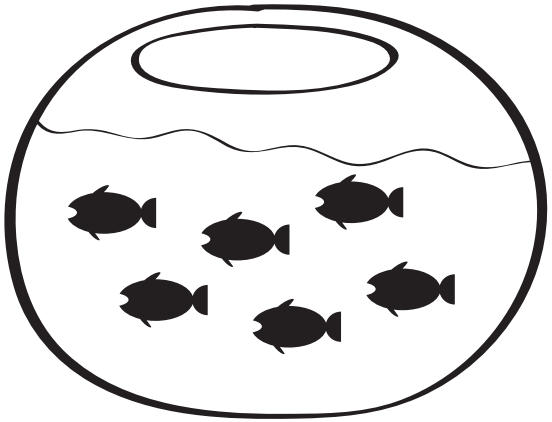

_____

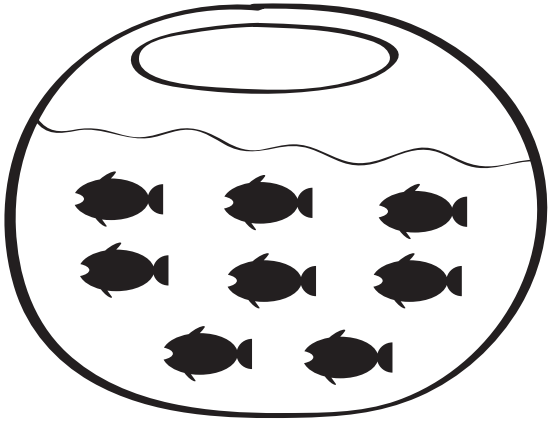

_____

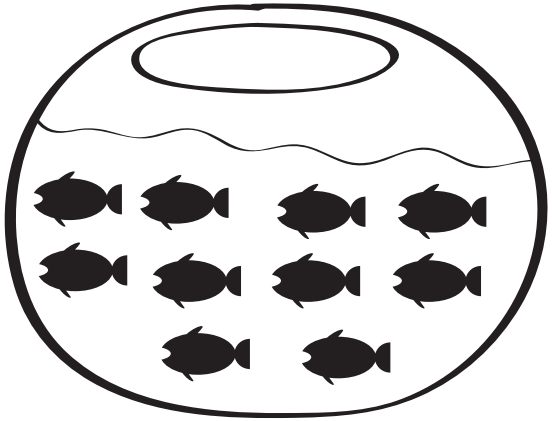

_____

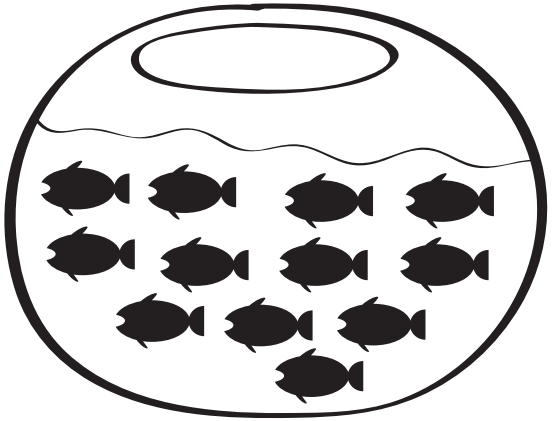

_____

Name_____