Which number is less?

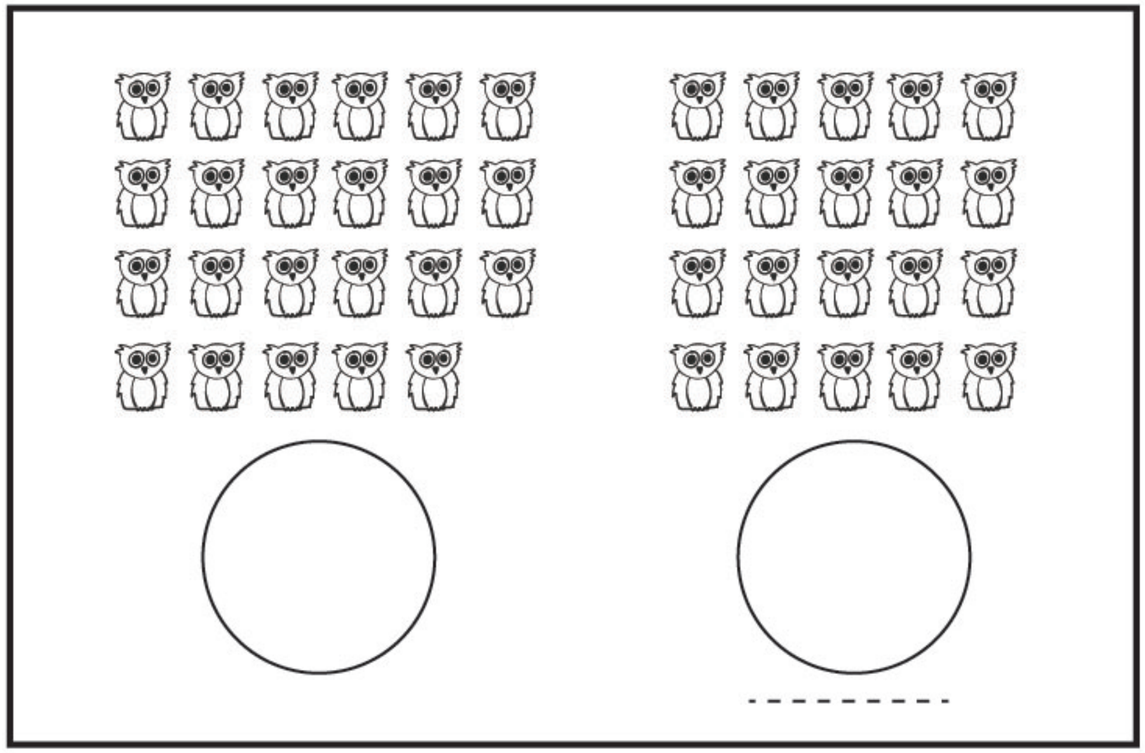

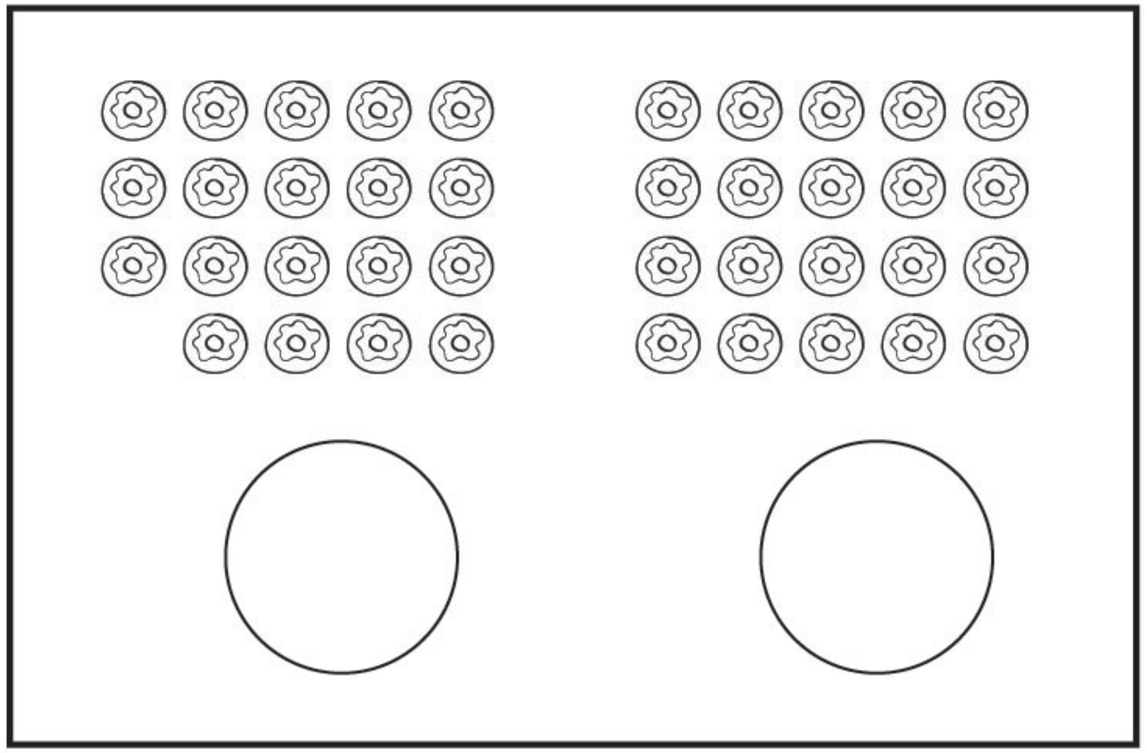

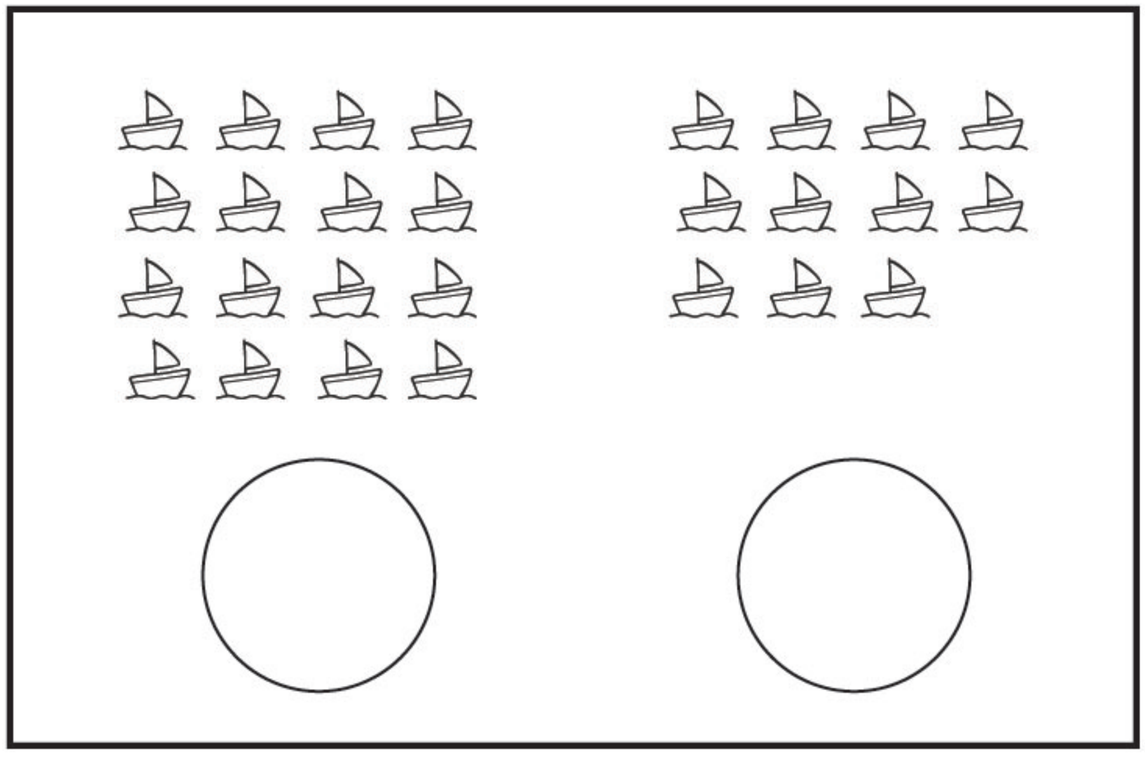

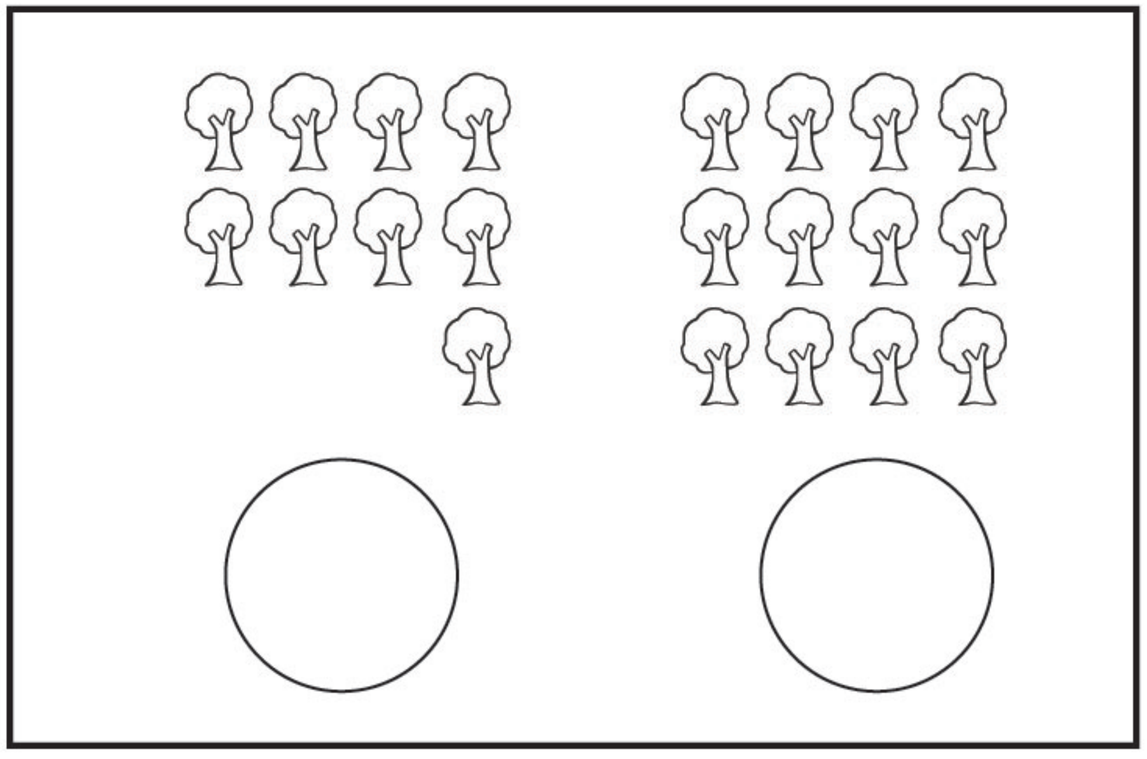

Count and write the numbers in the circle below each set. Draw a line under the number which is less.

Name _____