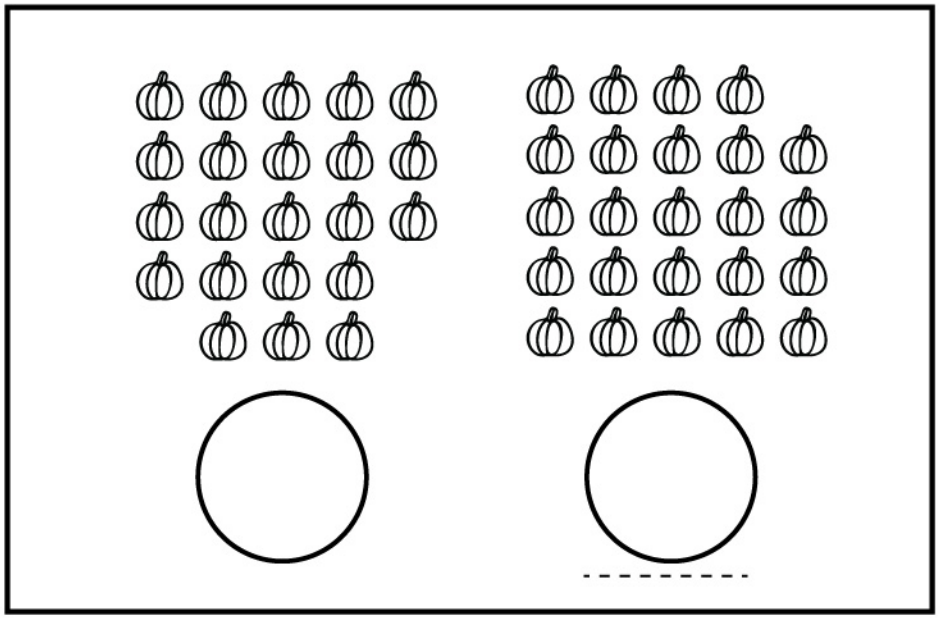

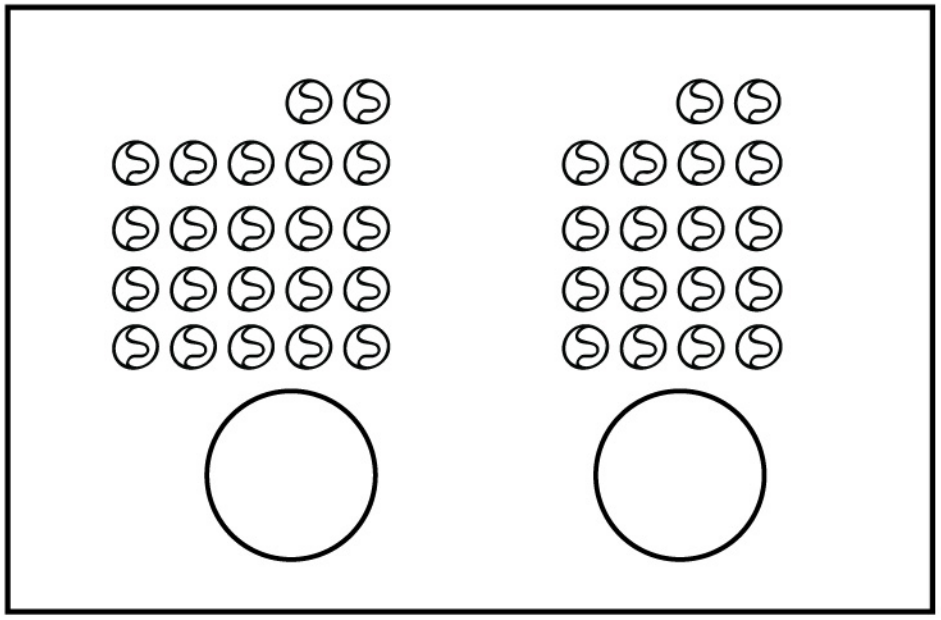

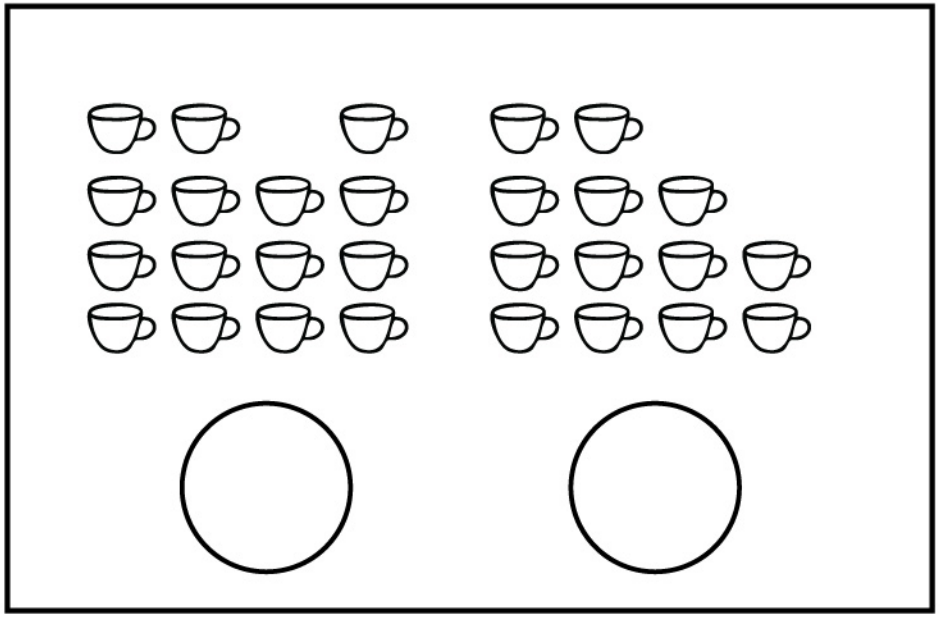

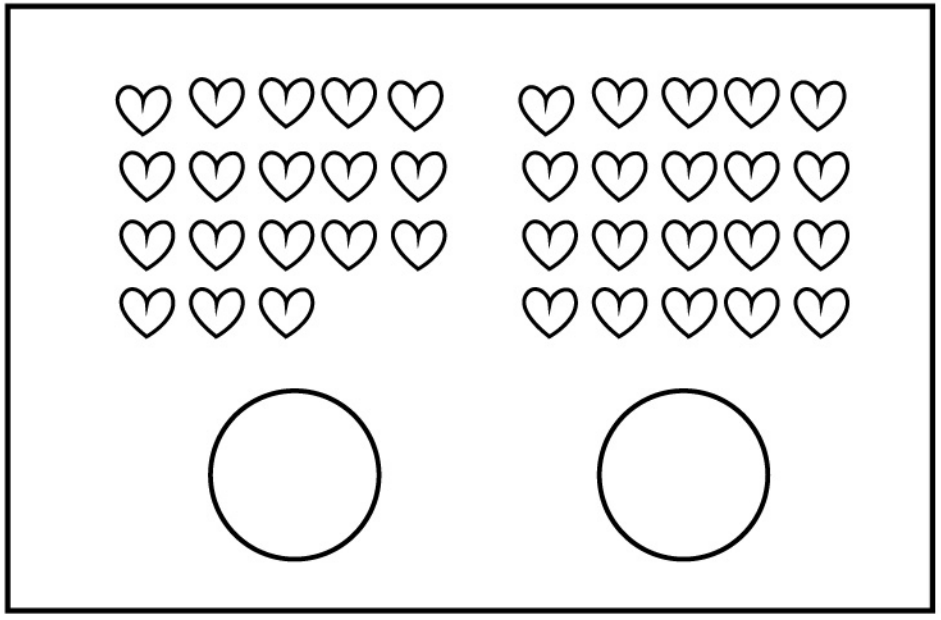

Which number is more?

Each box has two sets of items. Count them and write the numbers in the circle below them.

Draw a line under the number which is **more**.

Name_____