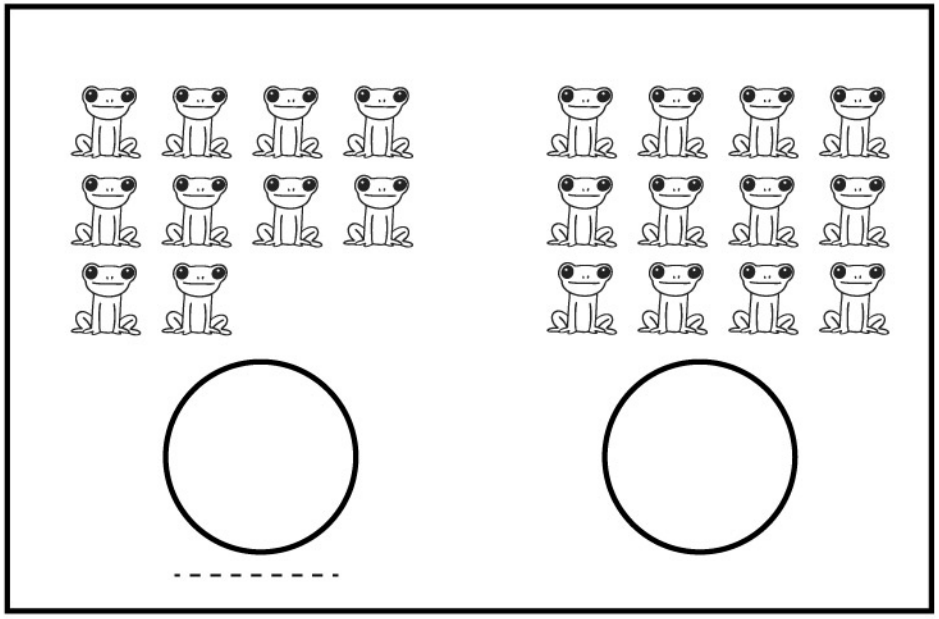

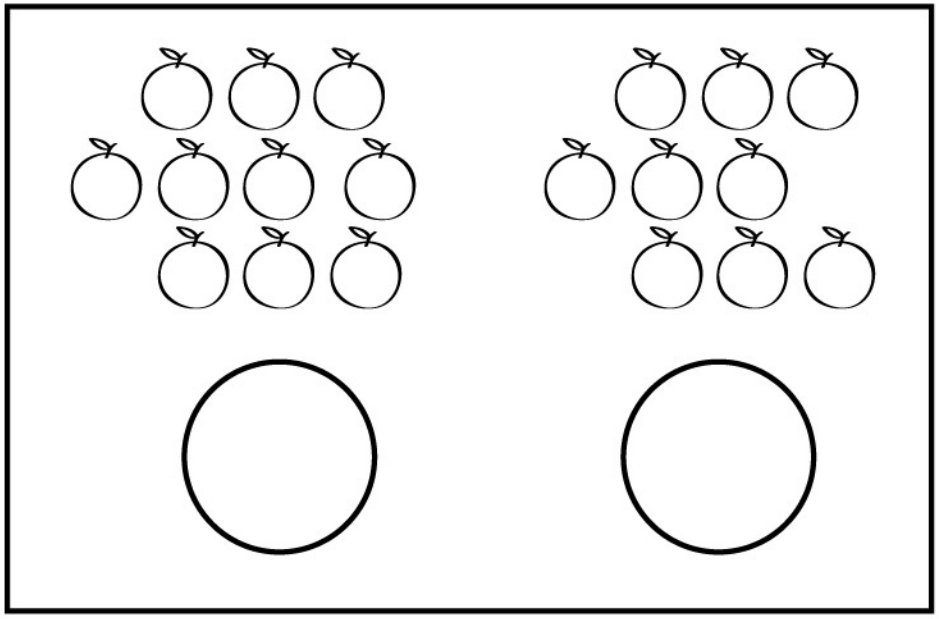

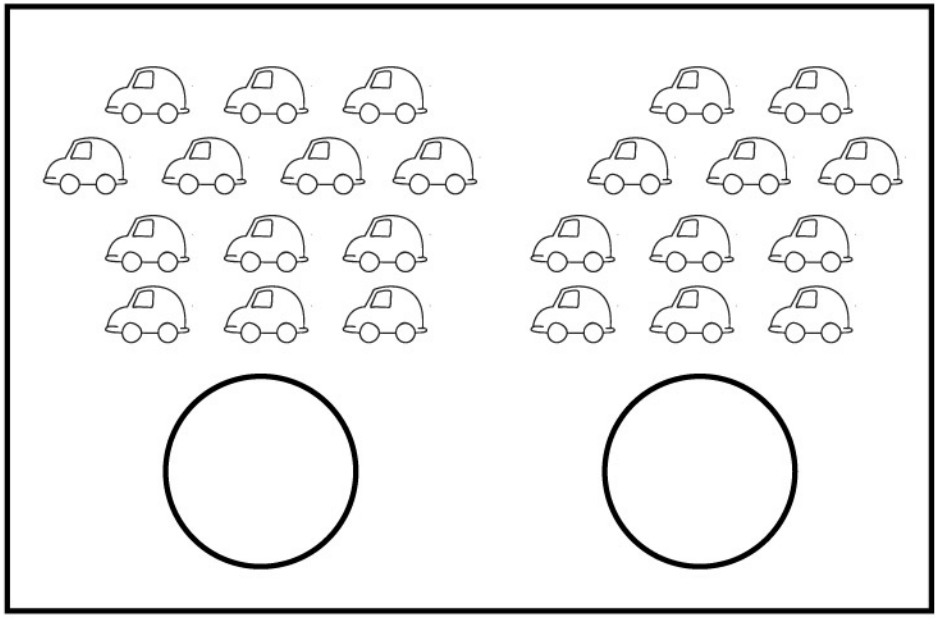

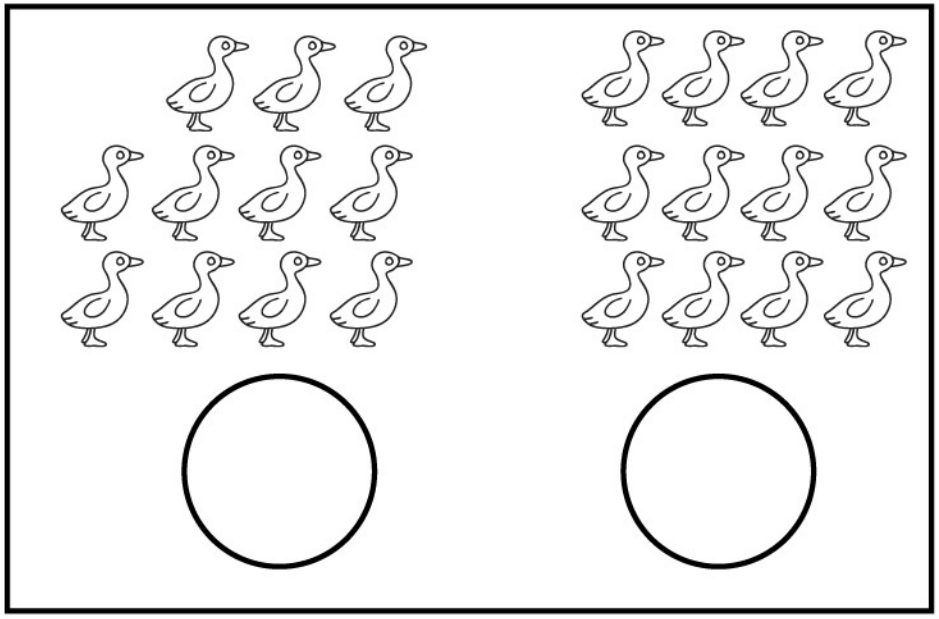

Activity: Which number is less?
Each box has two sets of items. Count them and write the numbers in the circle below them.
Draw a line under the number which is less.

Name_____