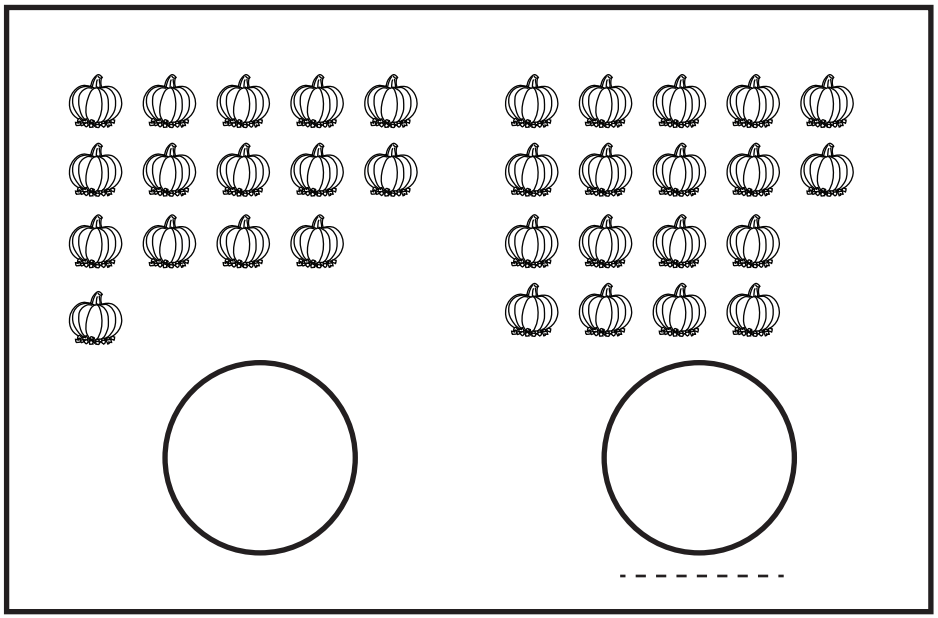

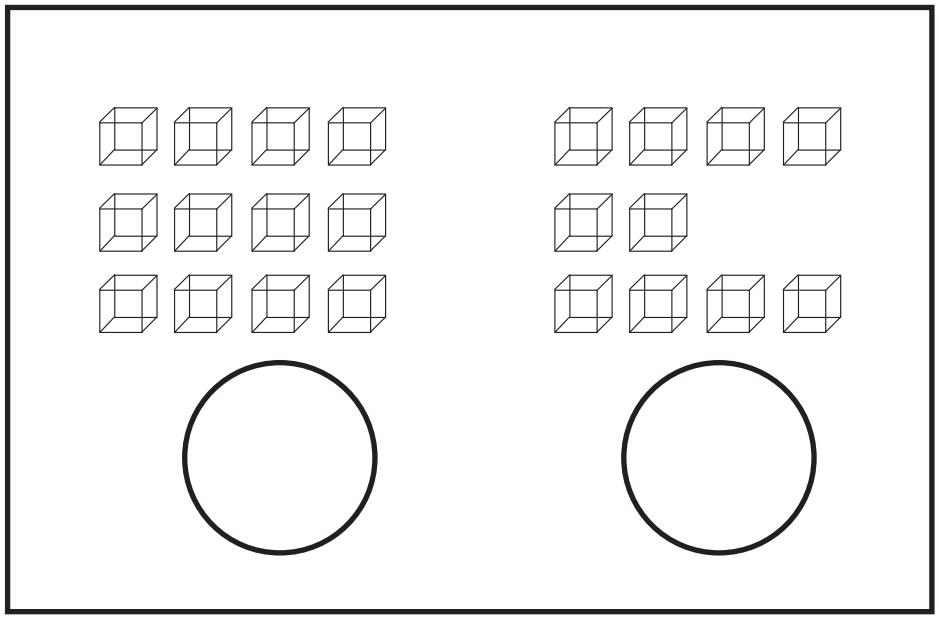

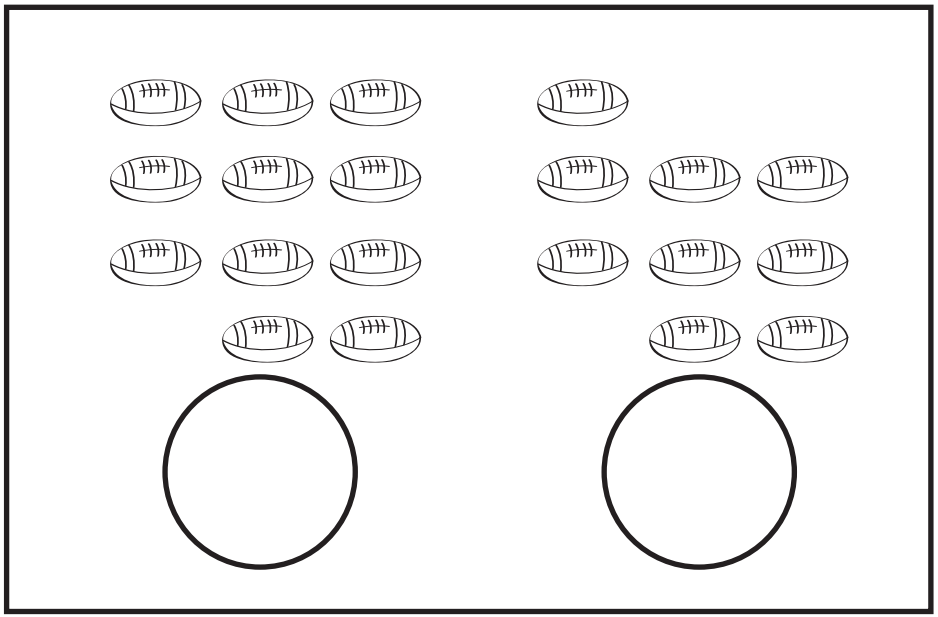

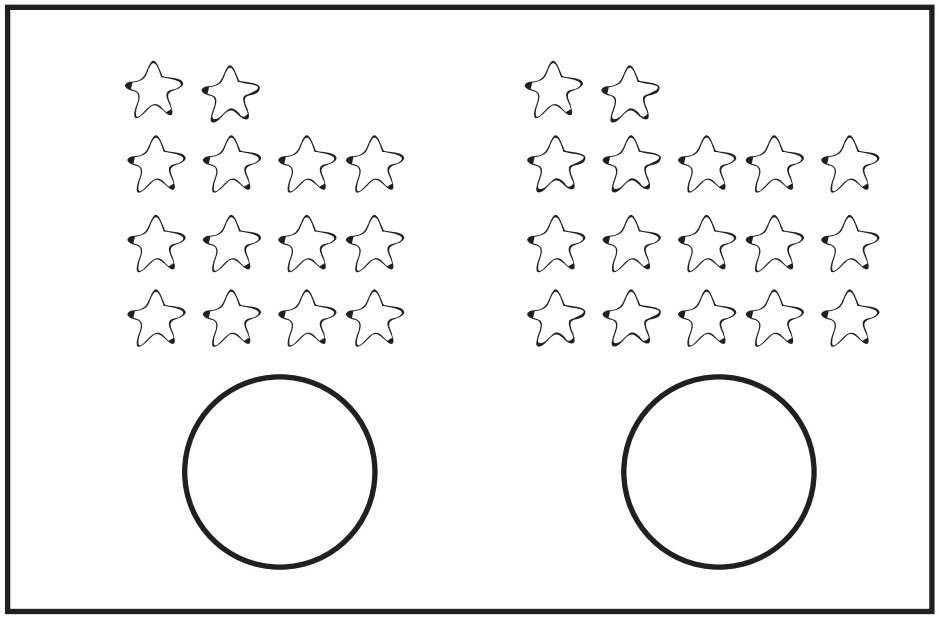

Activity: Which number is more?
Each box has two sets of items. Count them aloud and write the numbers in the circle below them.
Draw a line under the number which is more.

Name_____