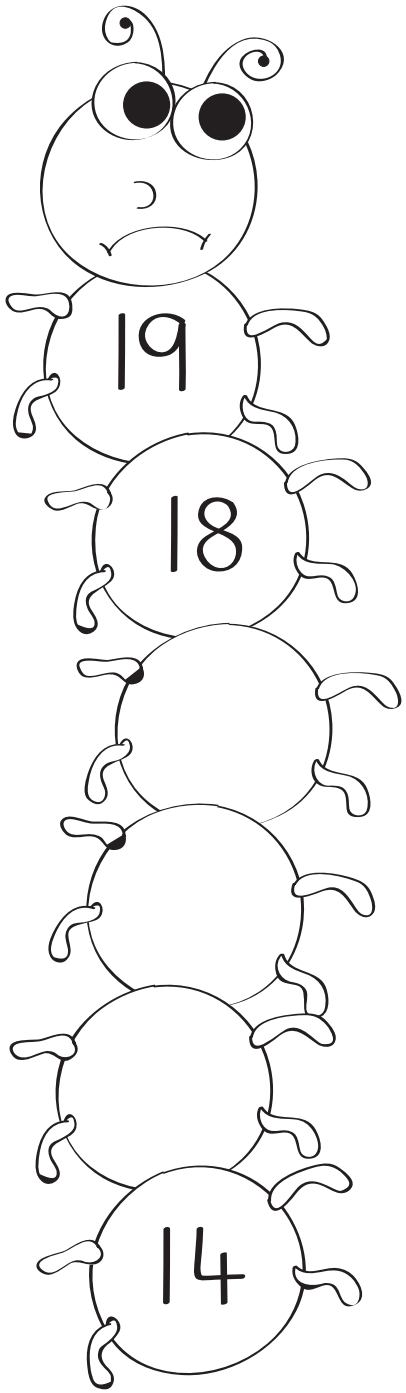

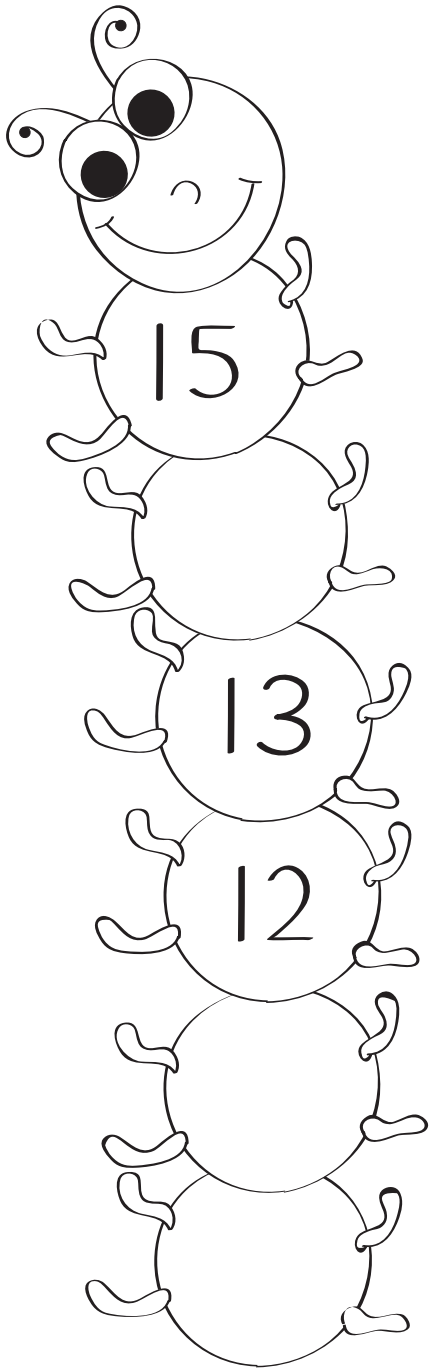

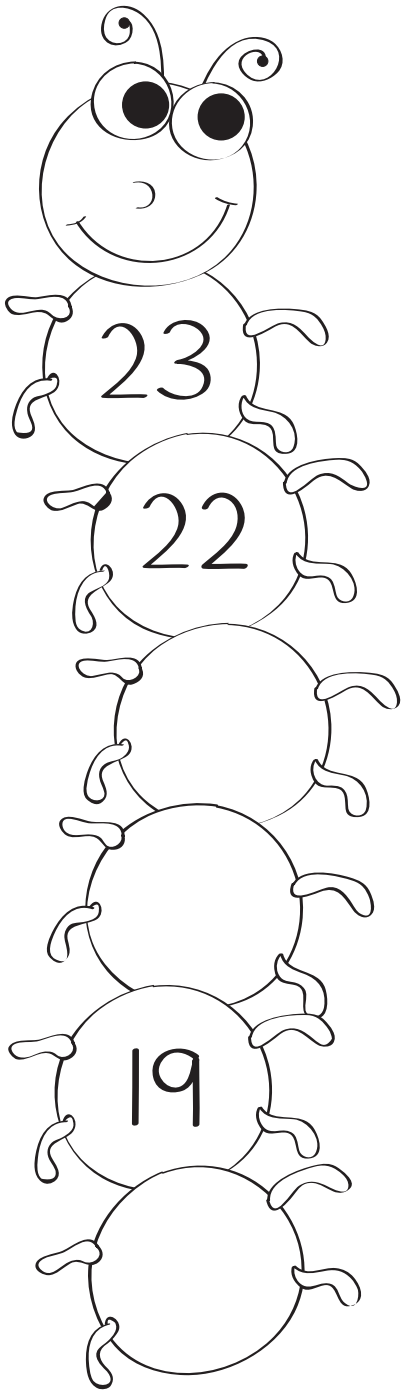

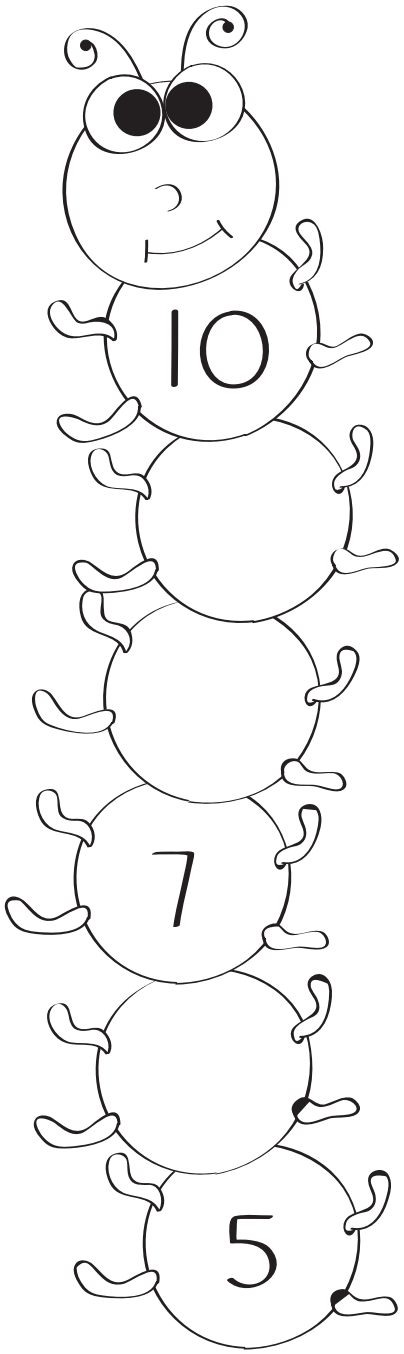

Can you count backwards? Counting backwards, write the missing numbers on each caterpillar.

Name_____

www.cleverlearner.com