The number in the middle octagon is missing its right and left neighbors. Can you find the missing numbers?

10 11 12	7	15
21	18	14
16	27	20
38	24	33

Name_____