Adding Dominos
Count the dots in the left half of the Dominos and write it down below it.
Then count the dots in the right half of the dominos and write it below it
Then count all the dots together in the set and write it down in the box.

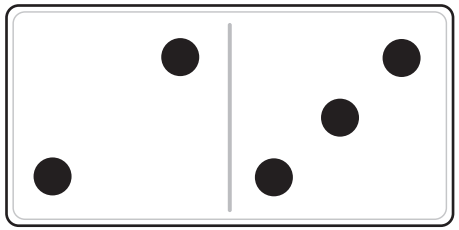

2 + 3 = 5

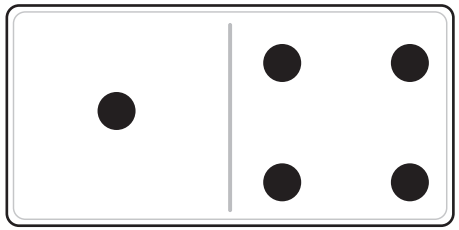

____ + ____ = ☐

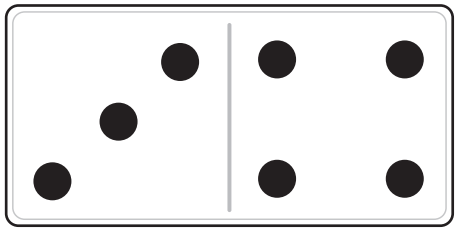

____ + ____ = ☐

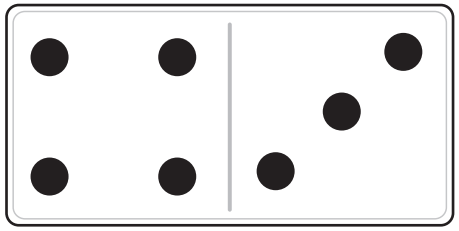

____ + ____ = ☐

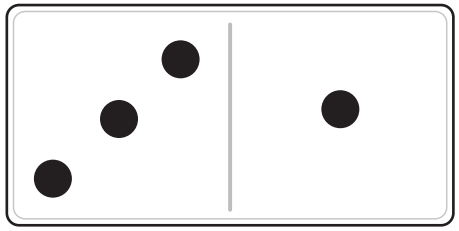

____ + ____ = ☐

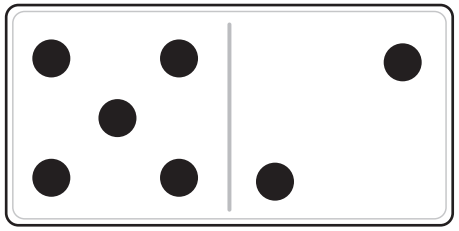

____ + ____ = ☐

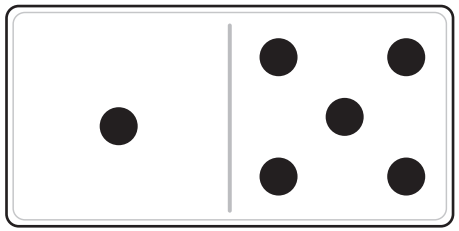

____ + ____ = ☐

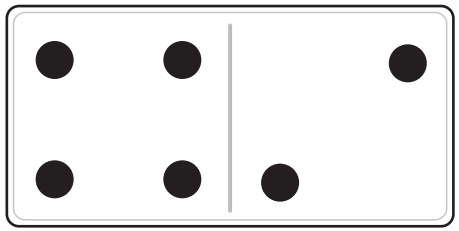

____ + ____ = ☐

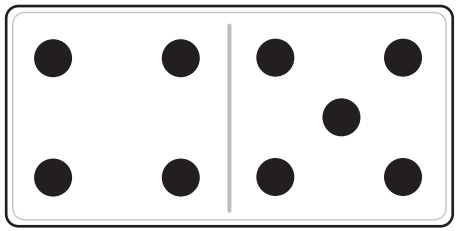

____ + ____ = ☐

Name_____

Free number activities from www.cleverlearner.com