







Weight Activity

Look at the pairs of objects below. Circle the object that is lighter than the other.



Name _____