Weight Activity

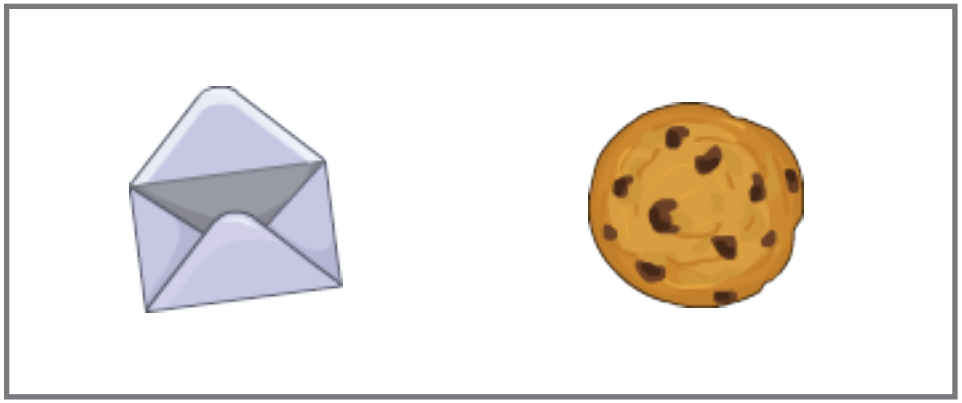

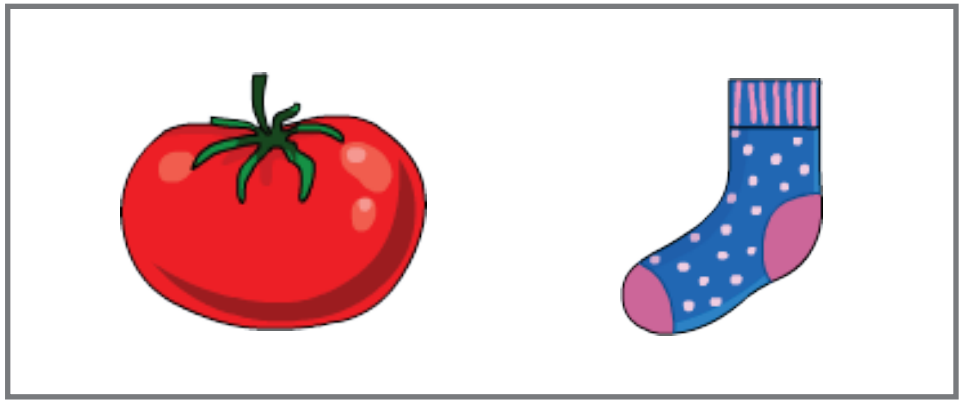

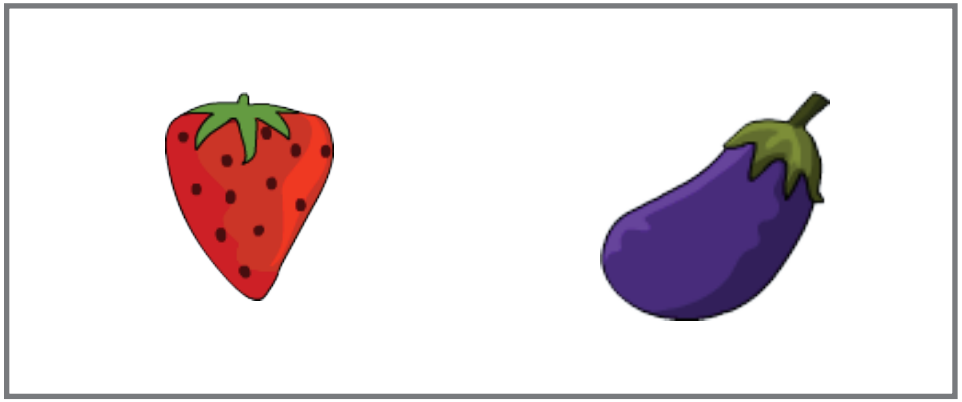

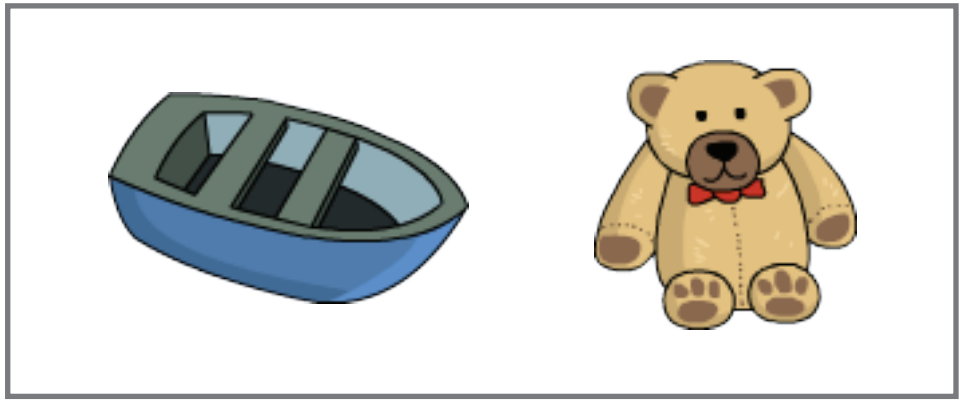

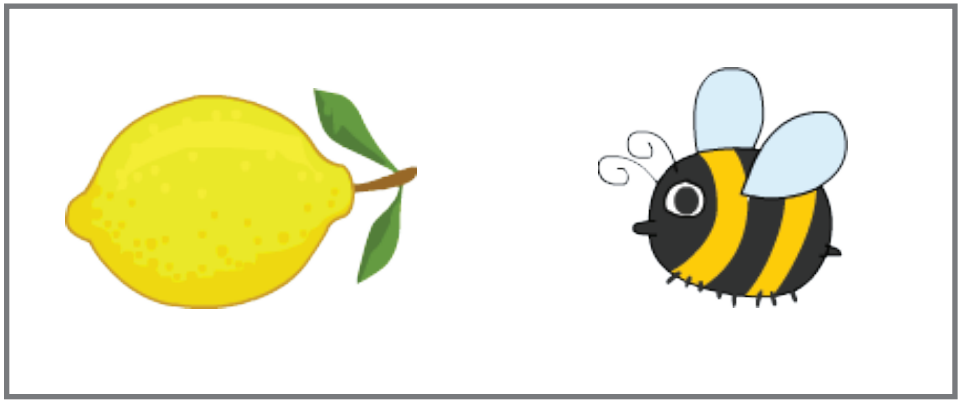

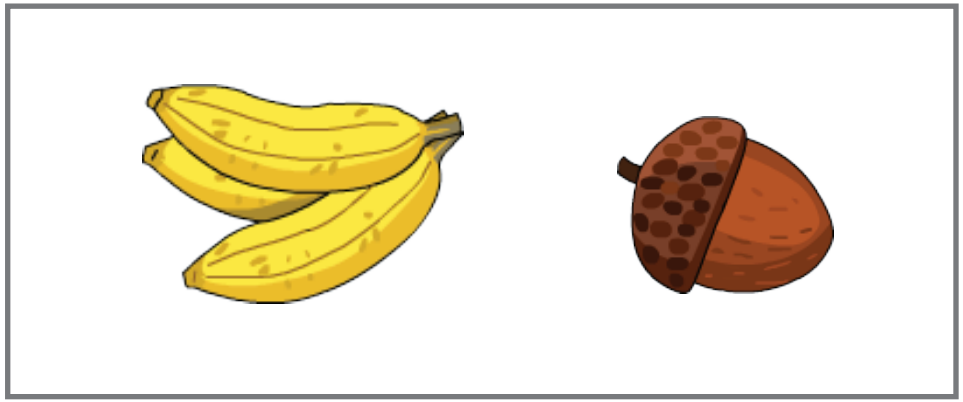

Look at the pairs of objects below. Circle the object that is heavier than the other.

Name _____