Name_____ Date _____

Count backwards and write the missing numbers.

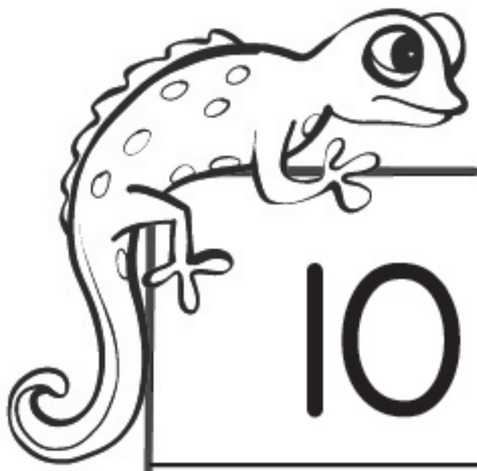

10	9			6
5		3		1

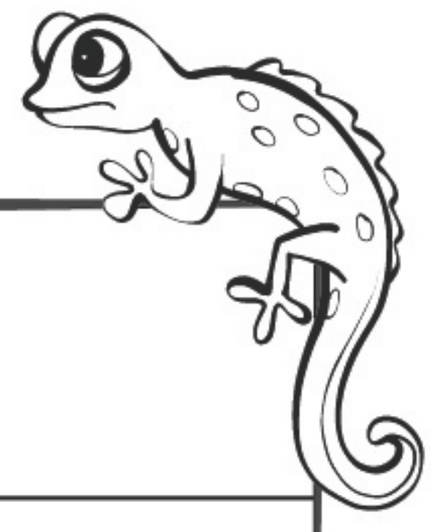

10		8		
	4		2	1

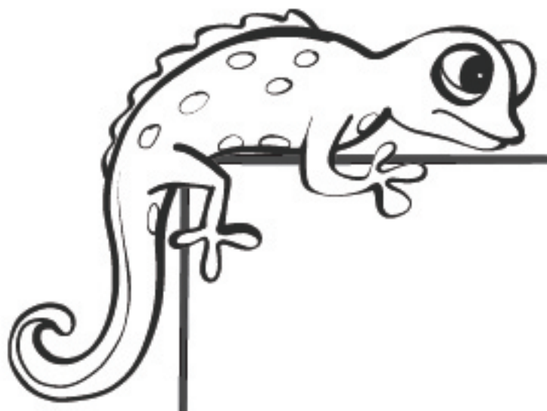

	9		7	
5		3		