Addition: Count each set of objects on each line and write it down. Add them and write the sum in the box

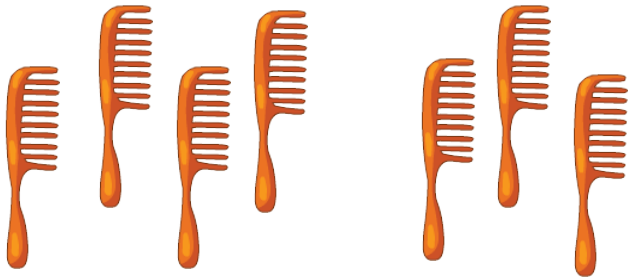

_____ + _____ = ☐

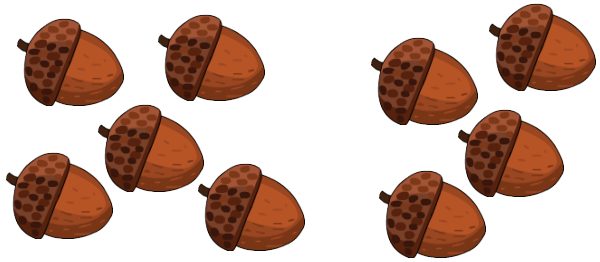

_____ + _____ = ☐

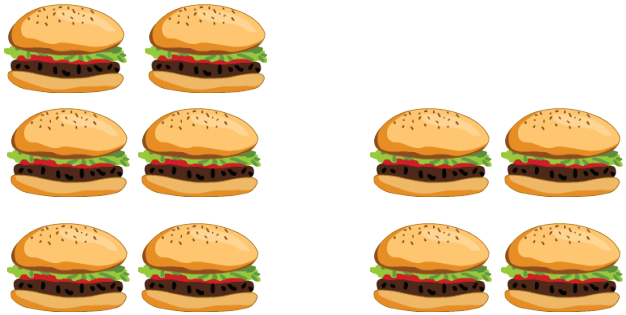

_____ + _____ = ☐

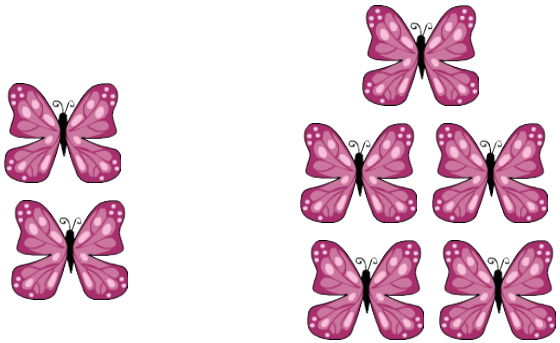

_____ + _____ = ☐

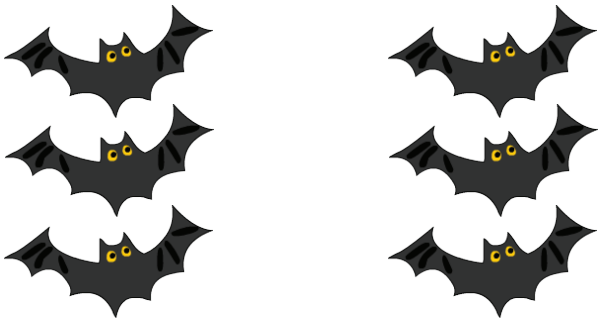

_____ + _____ = ☐

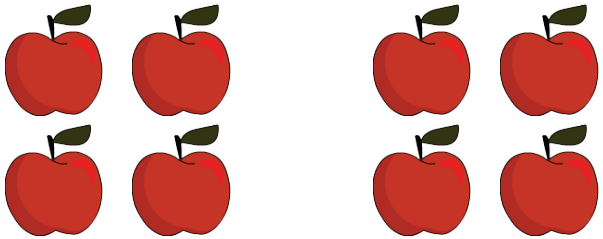

_____ + _____ = ☐

Name _____

Free number activities from www.cleverlearner.com