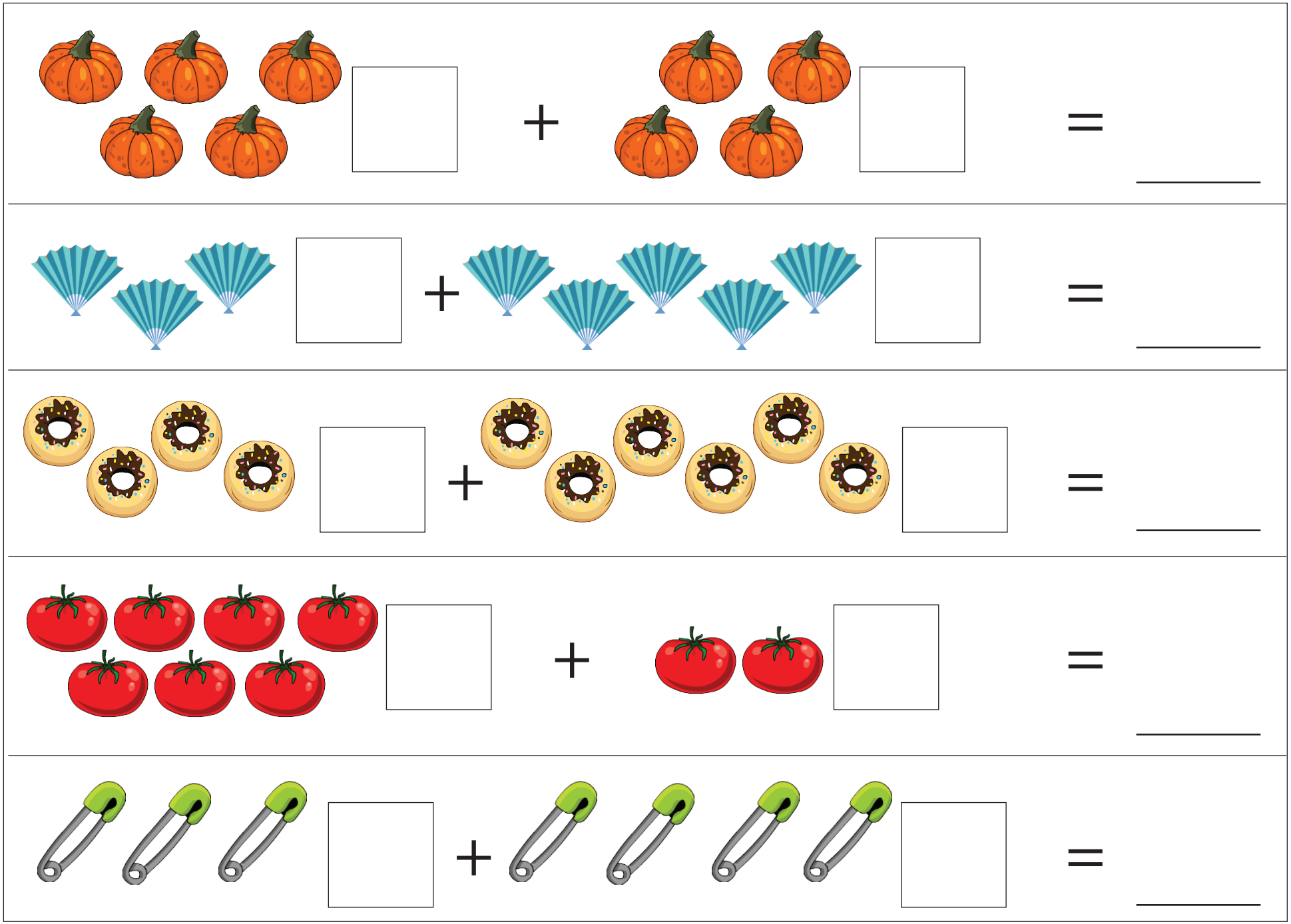

Addition: Count each set of objects on each line and write it in the box by it. Add them and write the sum on the line

Name _____

Free number activities from www.cleverlearner.com