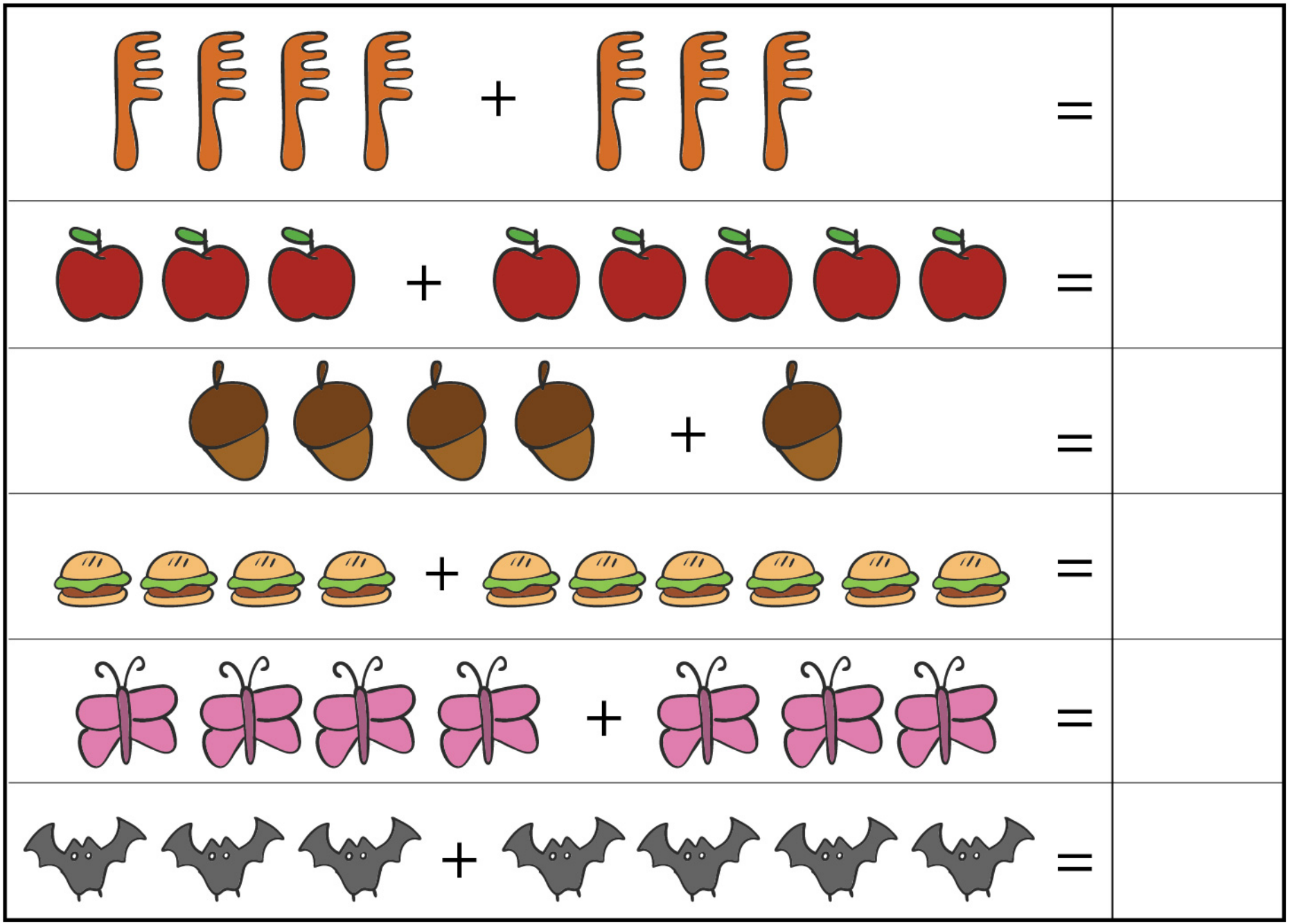

Count the two sets of objects on each line. Write the sum (total number of objects) in the box.

Name _____