Addition: Count the two sets of objects on each line. Write the sum (total number of objects) in the box

1. 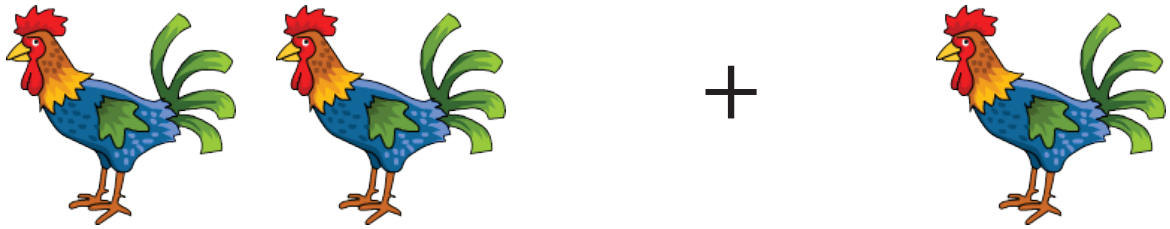

2. 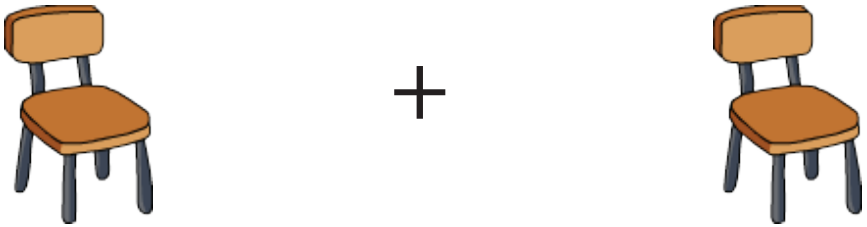

3. 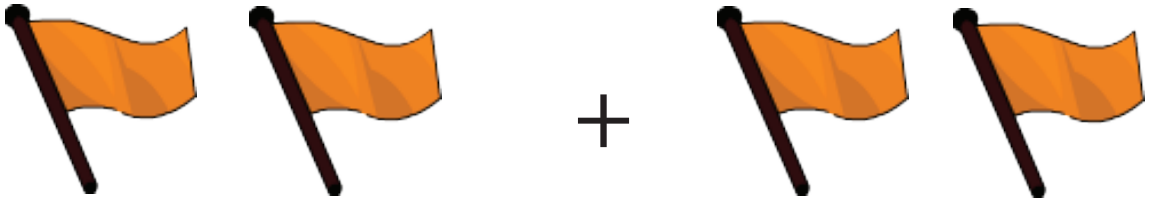

4. 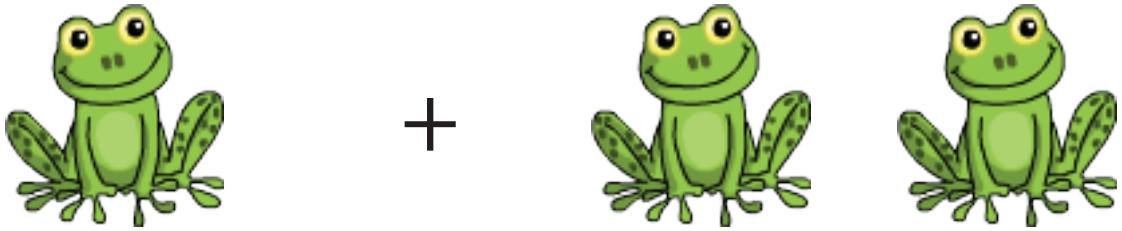

5. 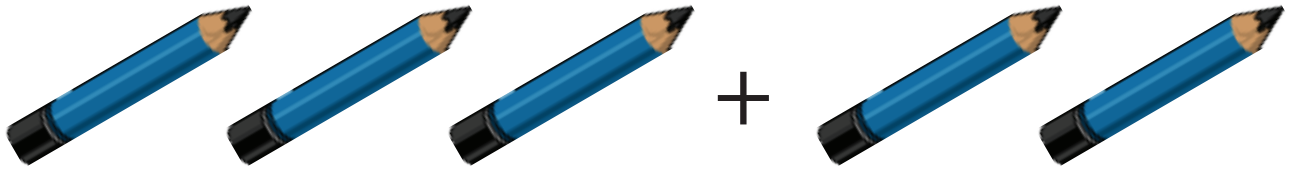

Name _____

Free number activities from www.cleverlearner.com