Name_____ Date _____

Circle the correct fractions

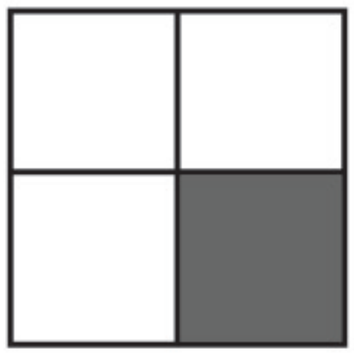

$\frac{1}{4}$ $\frac{1}{2}$

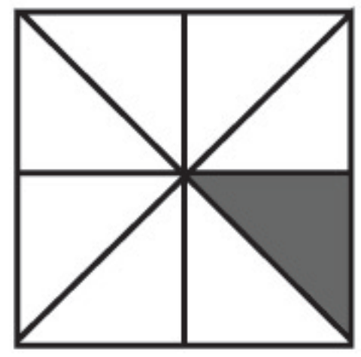

$\frac{1}{4}$ $\frac{1}{8}$

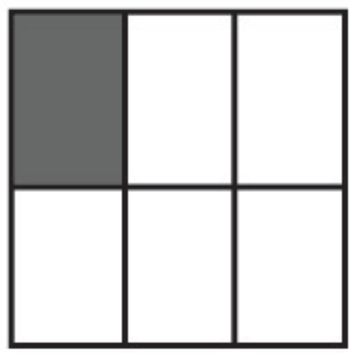

$\frac{1}{3}$ $\frac{1}{6}$

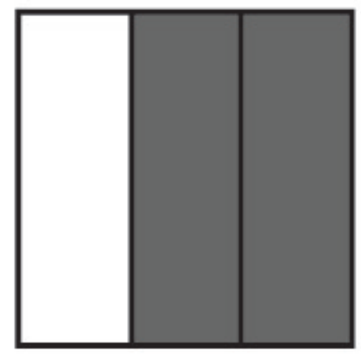

$\frac{2}{4}$ $\frac{2}{3}$

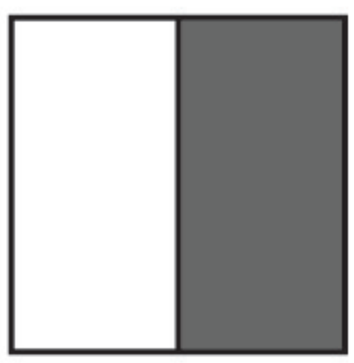

$\frac{1}{2}$ $\frac{3}{4}$

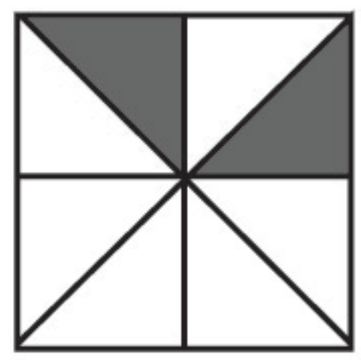

$\frac{2}{4}$ $\frac{2}{8}$

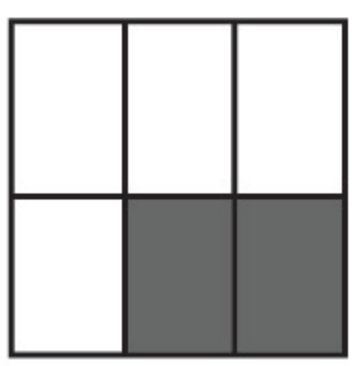

$\frac{1}{5}$ $\frac{2}{6}$

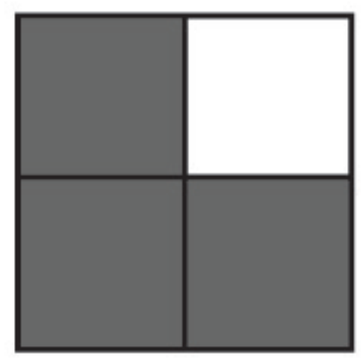

$\frac{2}{4}$ $\frac{3}{8}$

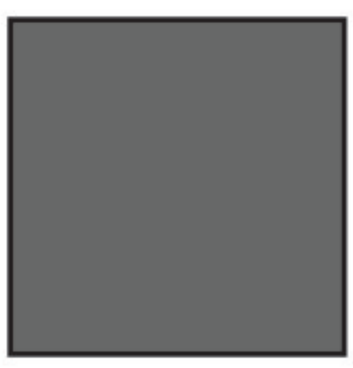

1 whole $\frac{1}{2}$

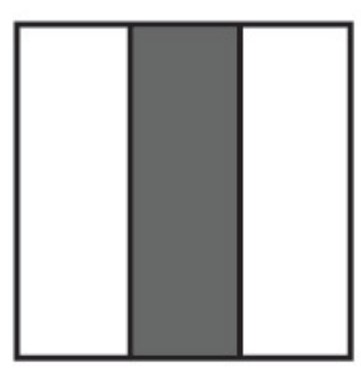

$\frac{2}{4}$ $\frac{1}{3}$